Spring

Maths Activity Booklet Answers

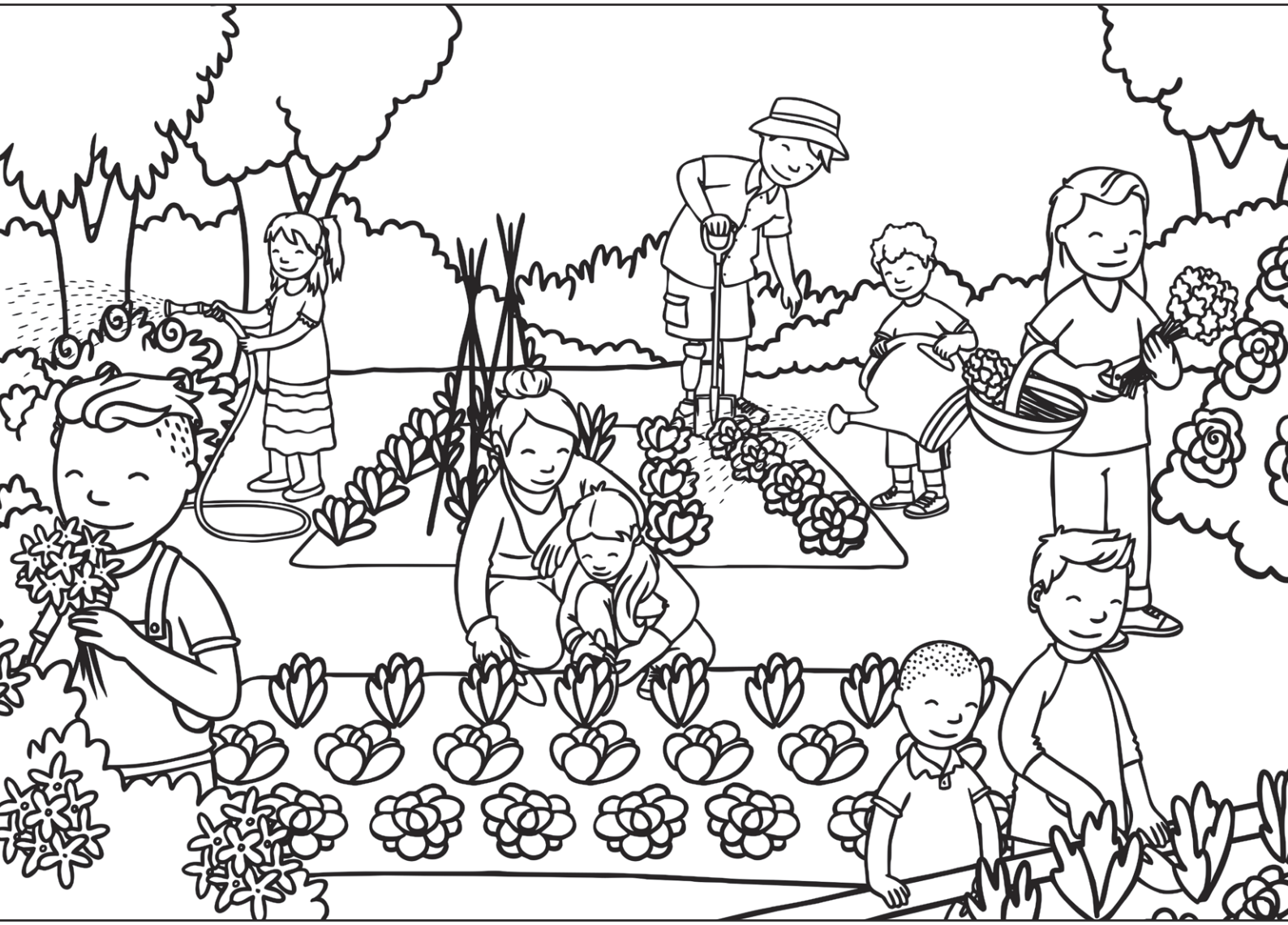

visit twinkl.com

Addition and Subtraction to 20 Colour by Number

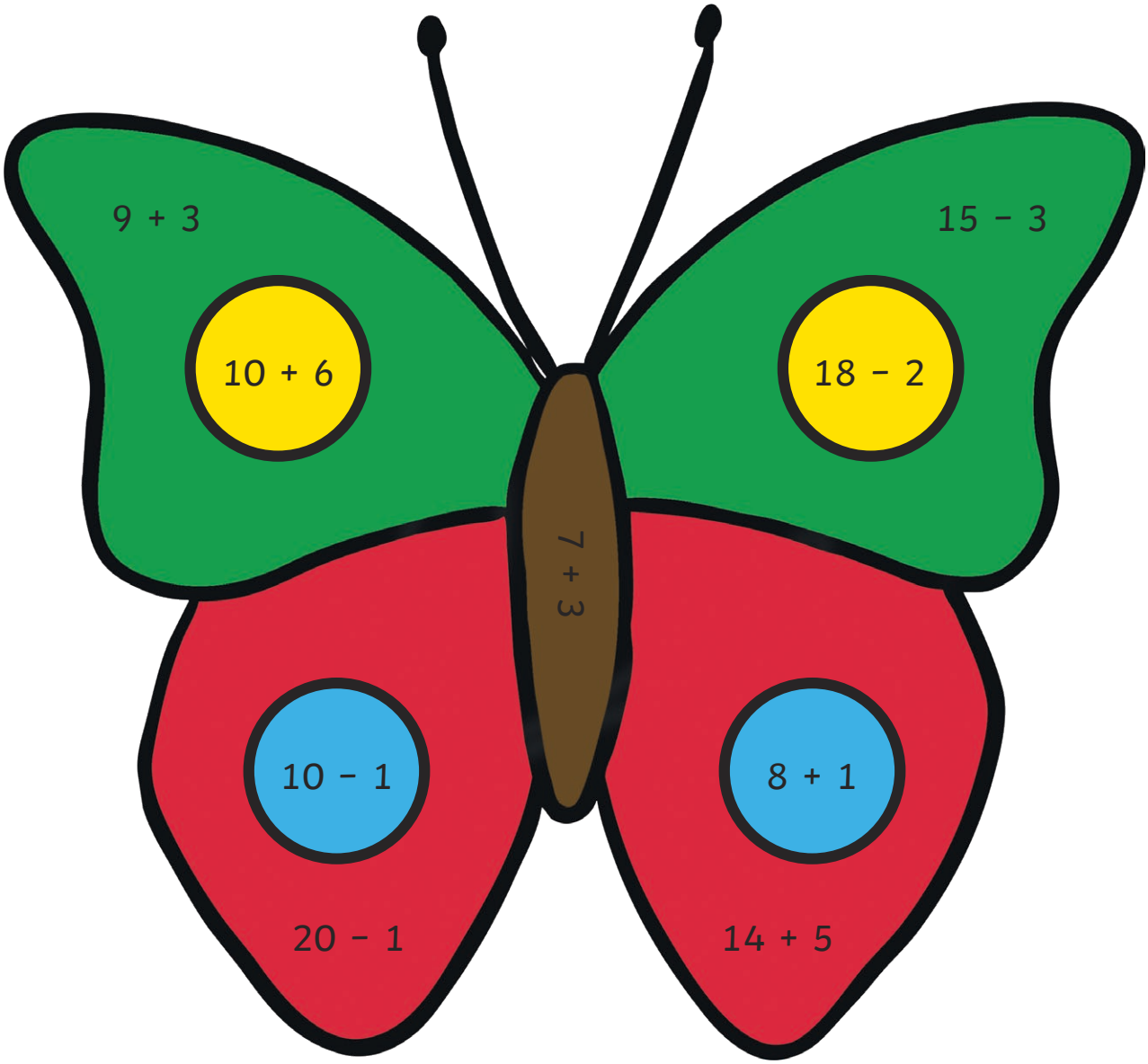

Solve the calculations to colour in this spring picture.

Answer:	19	16	12	10	9
Colour:	red	yellow	green	brown	blue

visit twinkl.com

Counting in 2s Dot to Dot

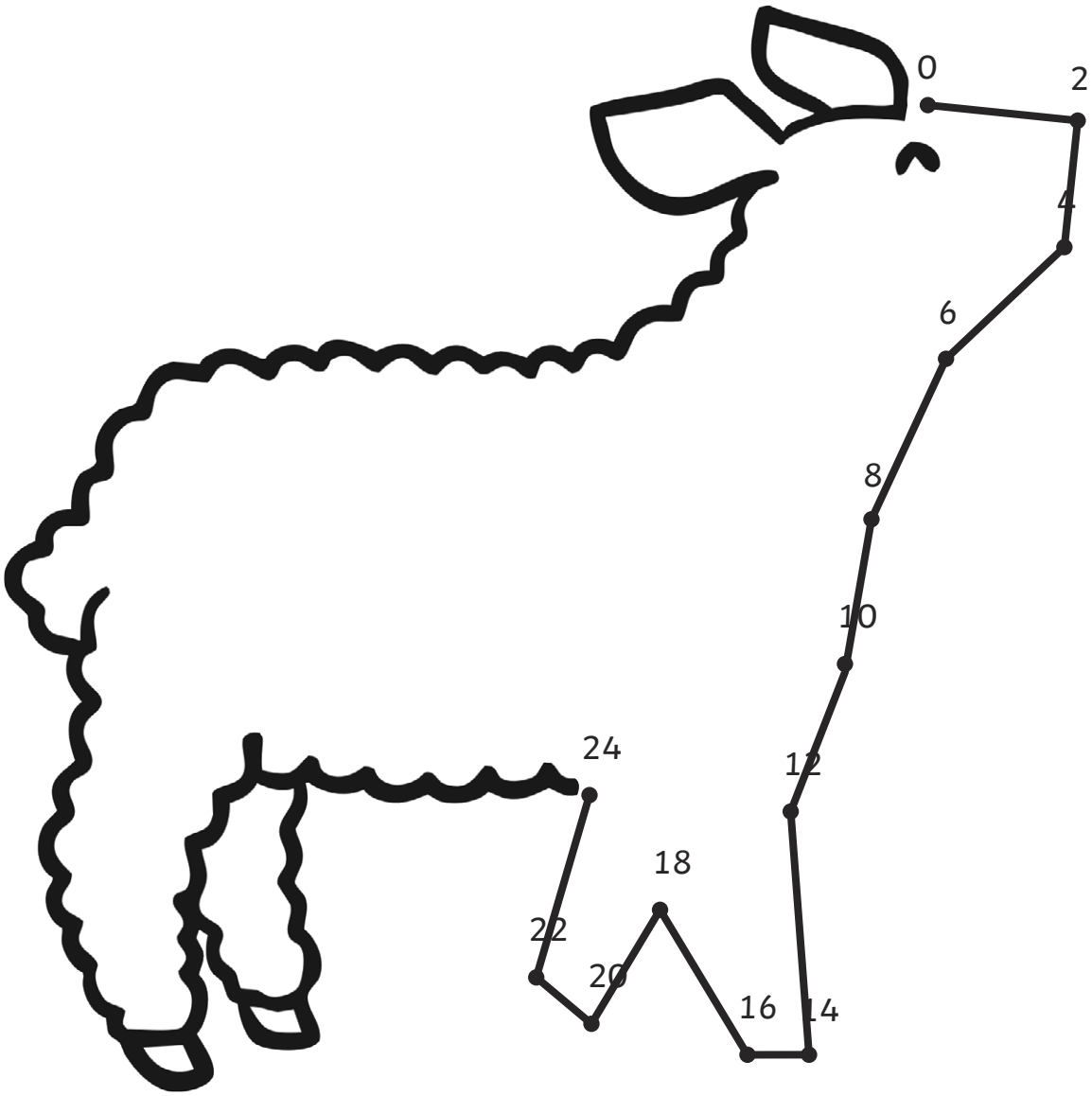

Join the dots to reveal the picture!

visit twinkl.com

Addition and Subtraction to 20 Spring Mosaic

Solve the calculations to reveal the hidden picture. Each answer has a special colour.

yellow = 0 to 8 green = 9 to 15 red = 16 to 20

			10 + 6			
			18 - 2			
	19 - 3	12 + 5	10 – 5	9 + 9	19 – 2	
	10 + 10	17 - 1	4 + 4	18 - 1	9 + 8	
			8 + 8			
			20 - 1			
			15 – 1			
	9 + 4		8 + 3		13 – 3	
		14 – 4	12 – 2	7 + 3		
			1 + 10			

Challenge

The flower has 4 petals. 2 fall off. How many petals are left? Write this problem as a calculation.

4 – 2 = 2

visit twinkl.com

I Spy and Count to 20

Count the spring objects and write the numeral and number words in the correct boxes.

Object	Numeral	Number Word	Object	Numeral	Number Word
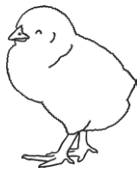	10	ten	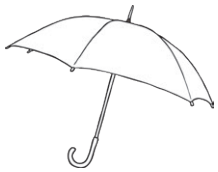	4	four
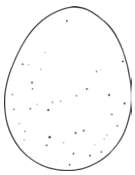	13	thirteen	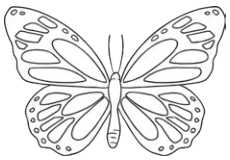	20	twenty
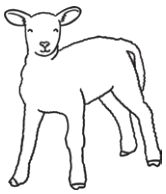	8	eight	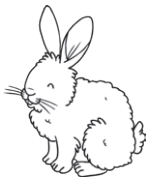	11	eleven
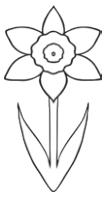	12	twelve	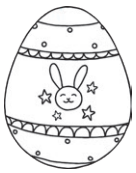	6	six
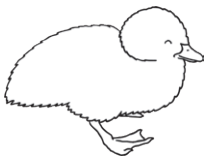	15	fifteen	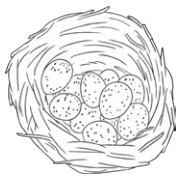	7	seven

visit twinkl.com

2D Shape Hunt

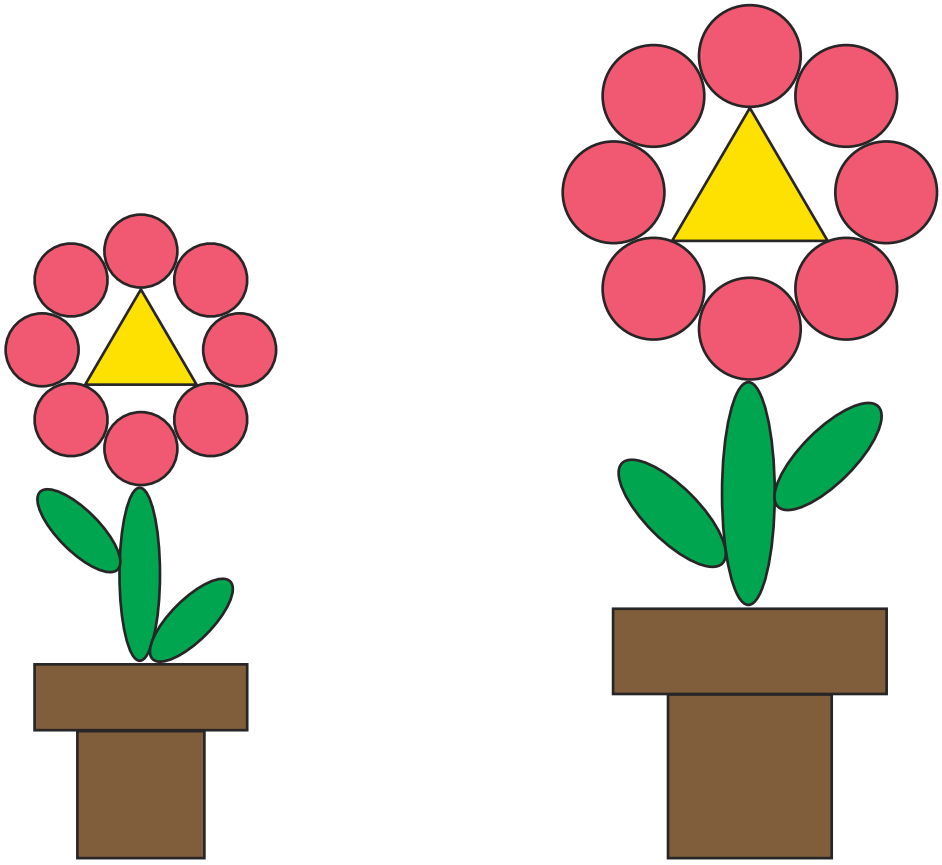

Count and colour the 2D shapes hidden in these spring flowers.

Shape	Colour	How many?
circle	pink	16
triangle	yellow	2
rectangle	brown	4
oval	green	6

visit twinkl.com

Number Representations to 20

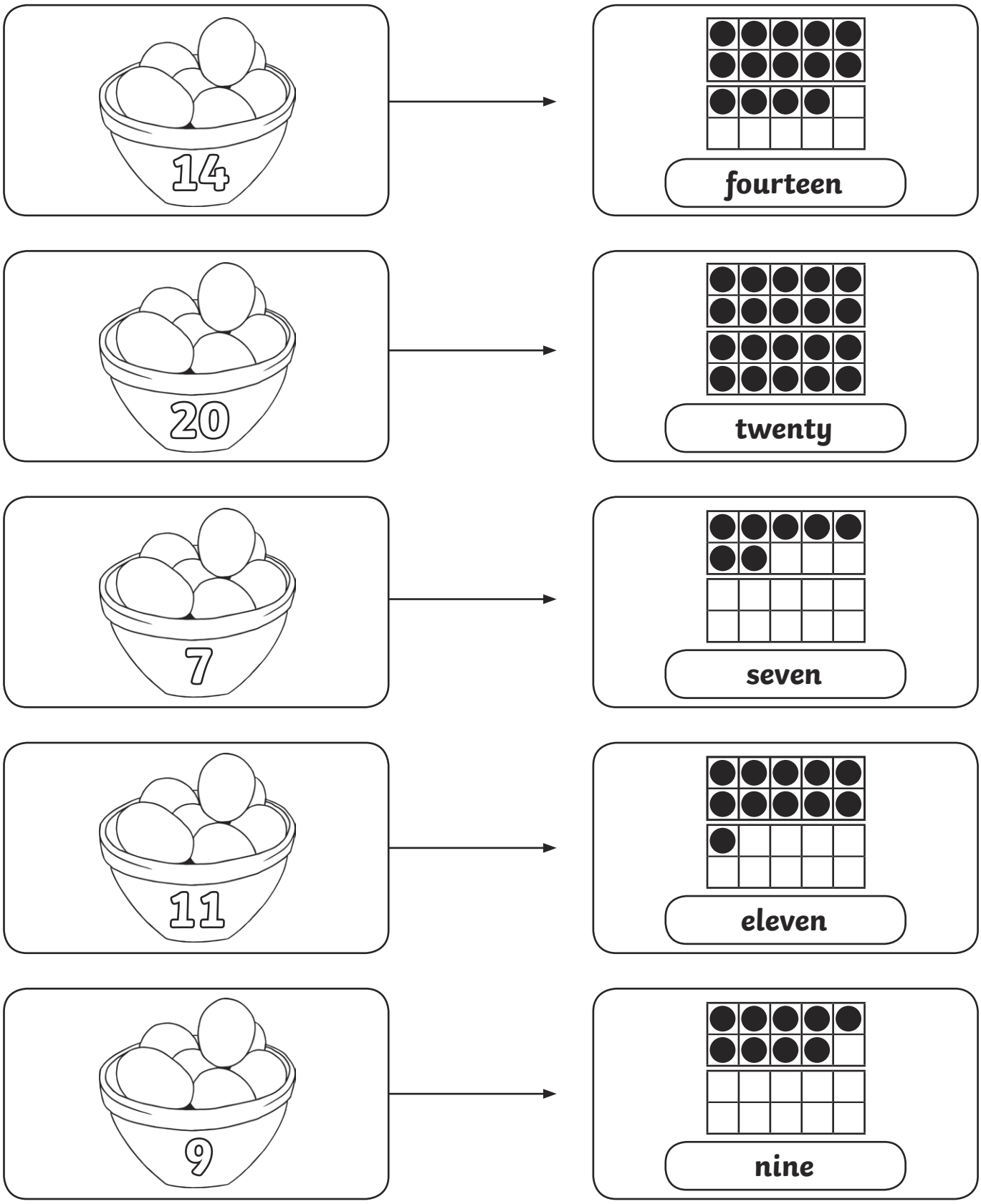

Draw circles in the ten-frames to represent the number on the egg basket. Write the number in words. The first one has been done for you.

visit twinkl.com

Spring Number Bonds

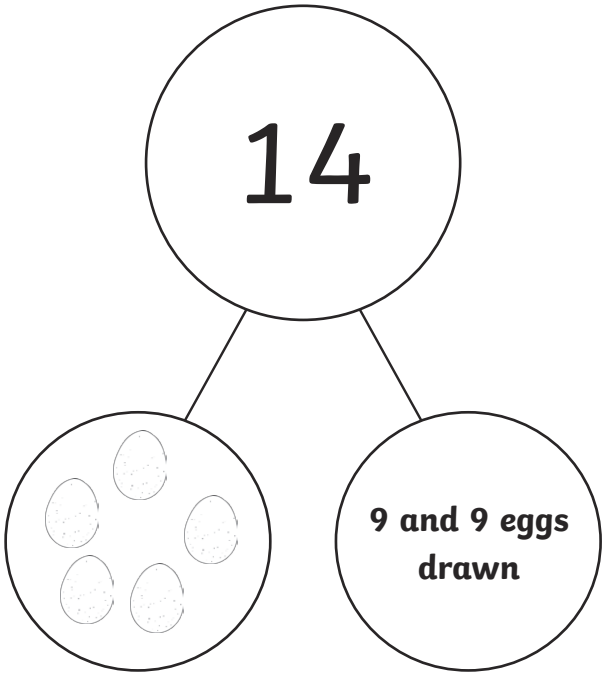

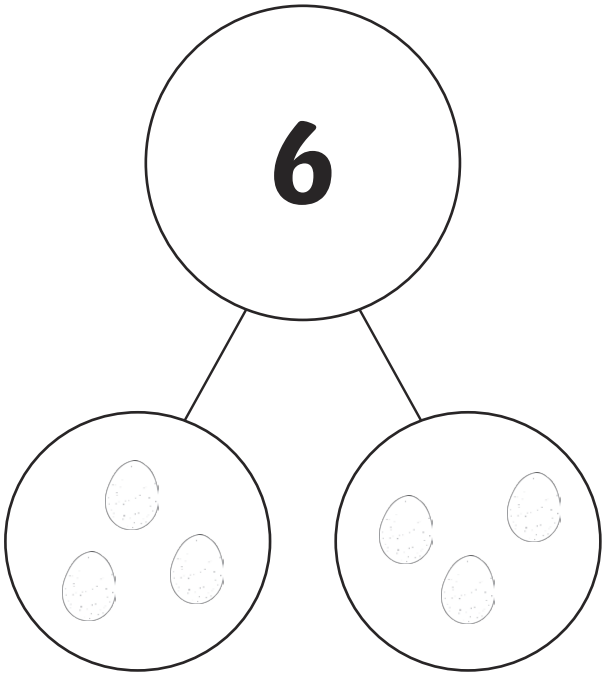

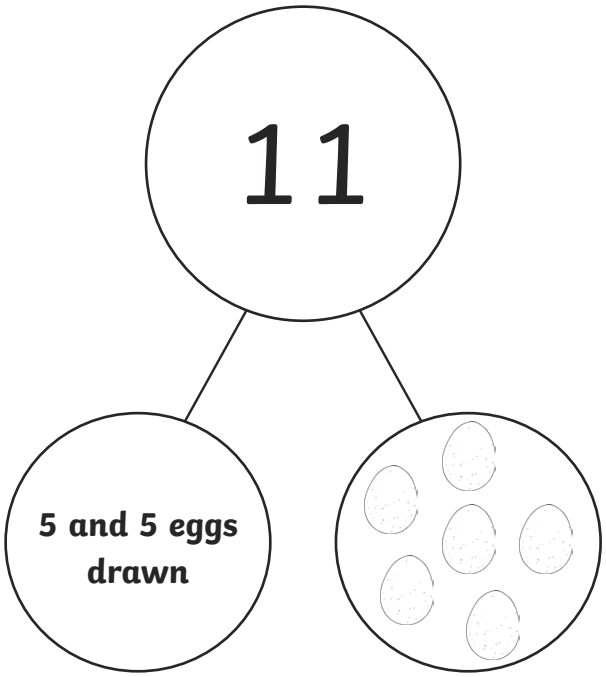

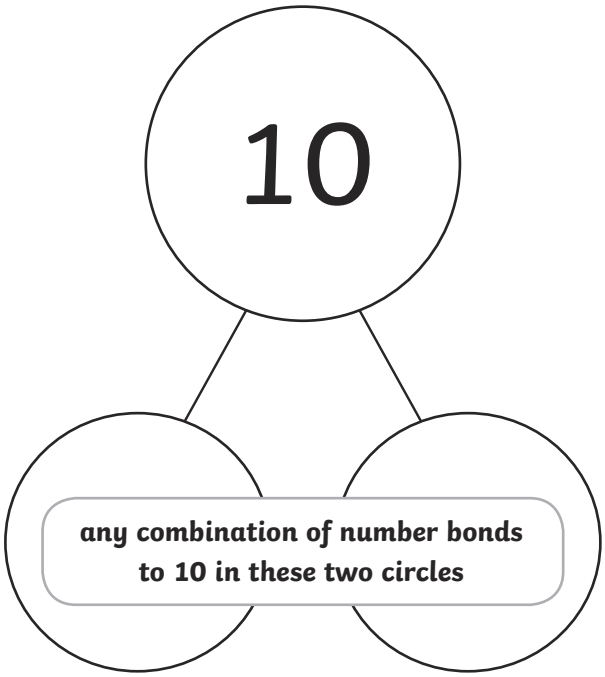

Complete the part-part-whole pictures by writing numbers or drawing the eggs in the empty circles.

visit twinkl.com

Measuring Length and Height

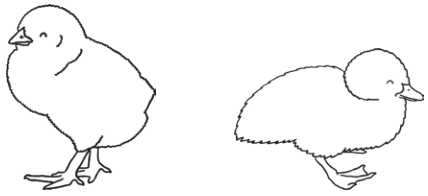

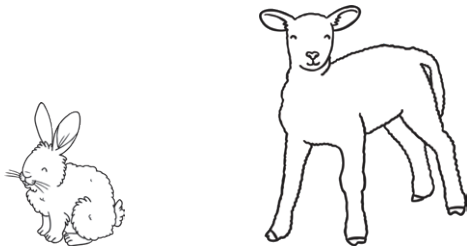

Use the words 'shorter' and 'taller' to make these sentences correct.

The chick is **taller** than the duckling.

The duckling is **shorter** than the chick.

The rabbit is **shorter** than the lamb.

The lamb is **taller** than the rabbit.

Are the sentences true or false? Ring the correct answer.

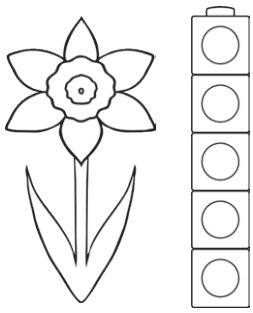

The daffodil is 5 cubes tall.

true false

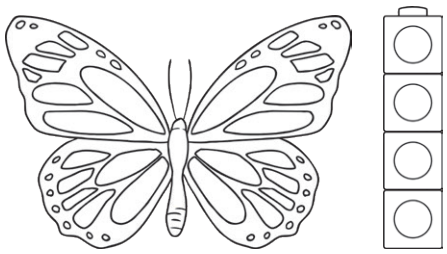

The butterfly is 10 cubes tall.

true **false**

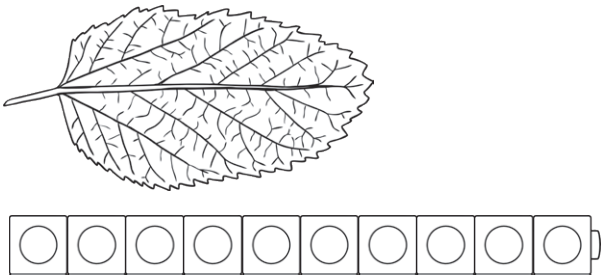

The leaf is 10 cubes long.

true **false**

Counting in 5s Mazes

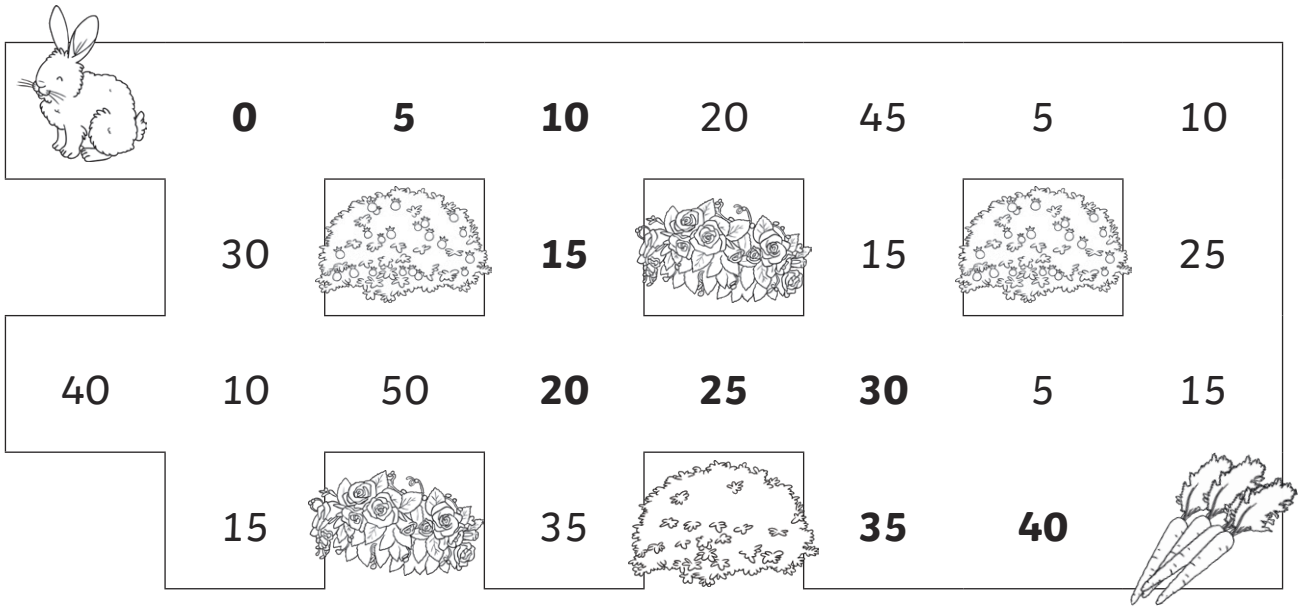

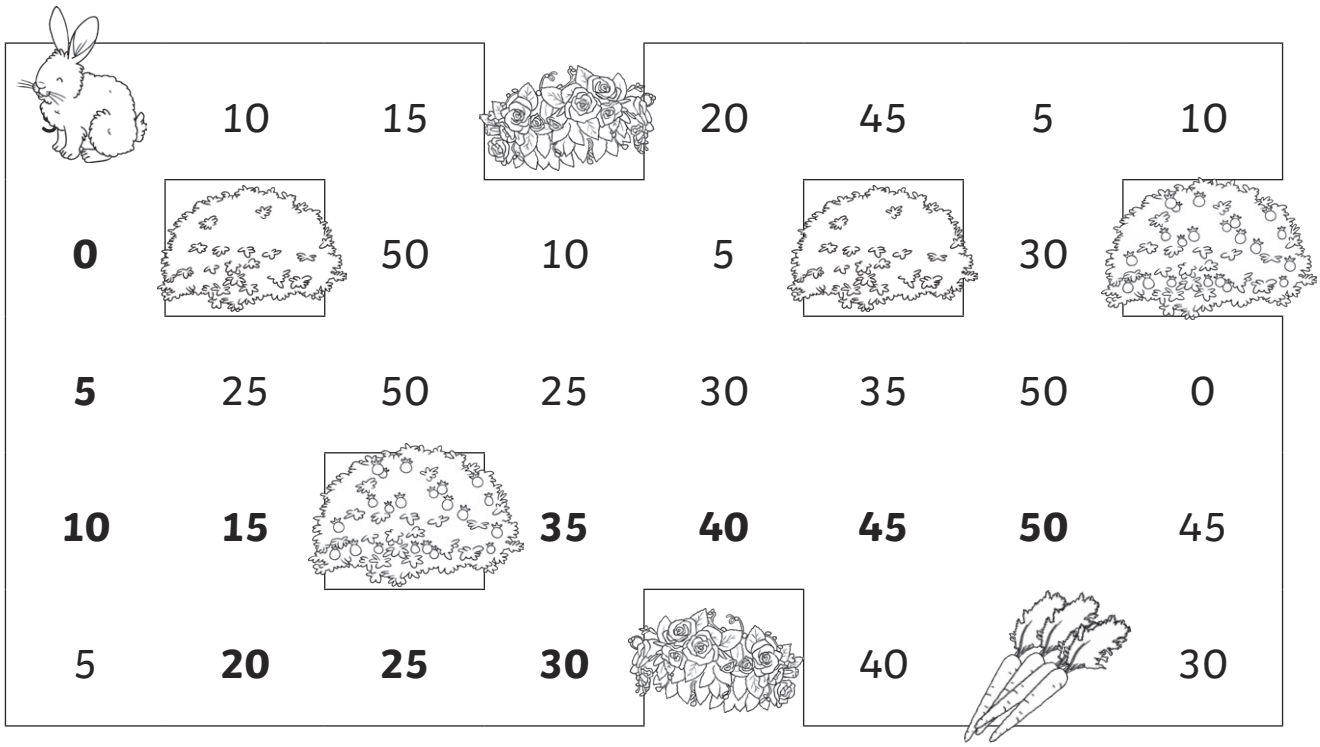

Help the rabbit find the path through the mazes to the carrots by counting on in fives from zero.

Challenge

Complete this sequence.

0	5	**10**	15	20	**25**	30	**35**	40	45	**50**

visit twinkl.com

Comparing Groups of Objects

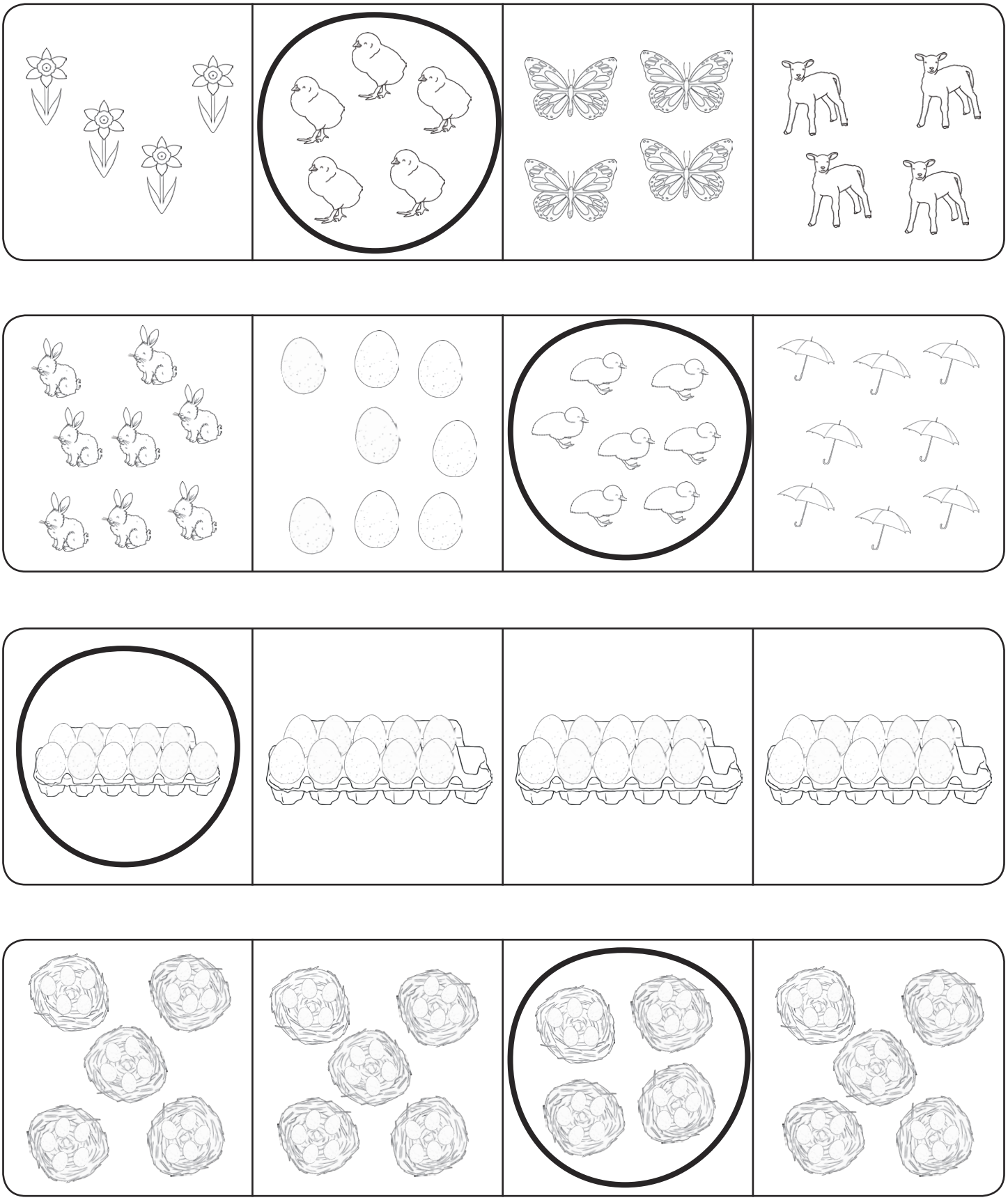

Count the items in each group and circle the odd one out in each row.

visit twinkl.com