Year 2

Addition and Subtraction

Name _____

1

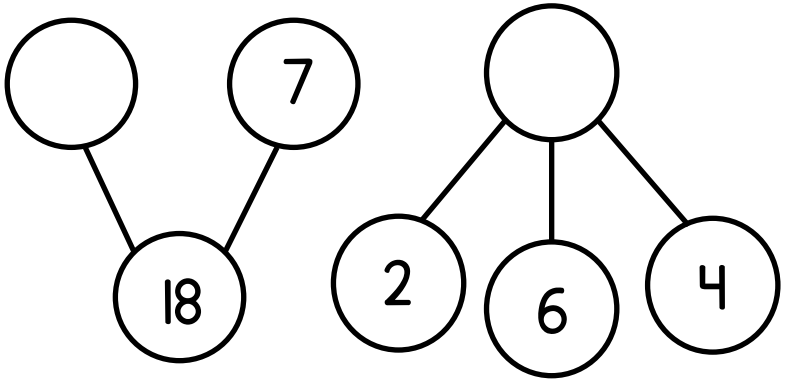

Complete the part-whole models.

2 marks

2 Use the bar model to complete the number sentences.

25	
18	7

$7 + \square = 25$ $\square - \square = 18$

2 marks

3 Complete the missing boxes.

10 less	Number	10 more
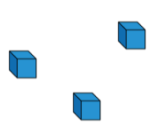	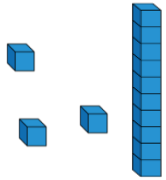	
	fifteen	twenty-five

2 marks

4 Jack makes this number.

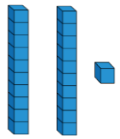

Meg makes this number.

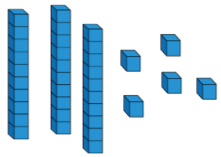

What is the total of their numbers?

_____

1 mark

5

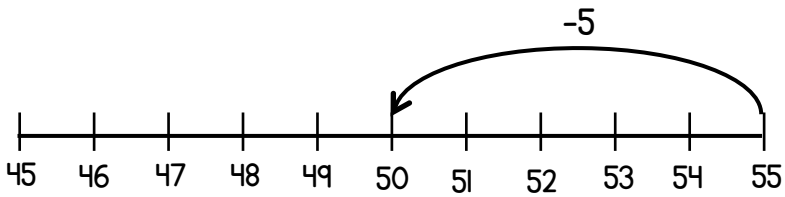

Amir is working out 55 − 8 =

He uses a number line.

Complete Amir's method.

1 mark

6 Circle **two** numbers which total 100

35 45 55 65 75

1 mark

7 Dan has 28 grapes.

He eats 12 grapes.

How many grapes are left?

_____

1 mark

8 Here are three digit cards.

4	6	7

Use the cards to find two different ways to complete the number sentence.

☐ + ☐ ☐ = 53

☐ + ☐ ☐ = 53

2 marks

Circle how confident you feel with addition & subtraction.

1	2	3	4	5
Not confident				Very confident